Name : _____ Score : _____

Measuring Weight

Measure the weight of each object.

1)

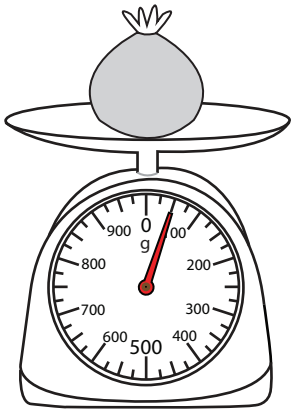

_____ g

2)

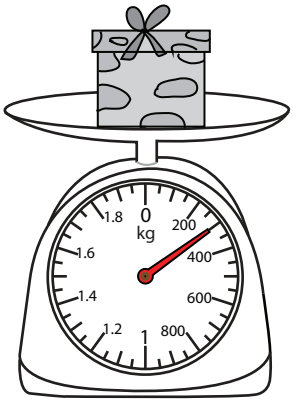

_____ g

3)

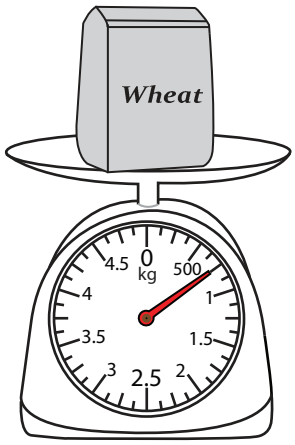

_____ g

4)

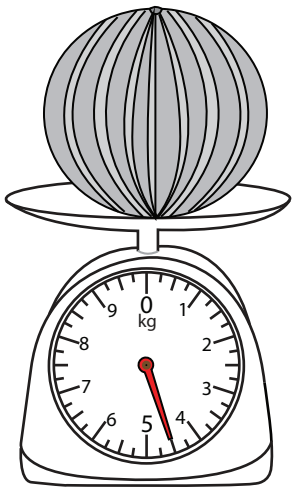

_____ kg

5)

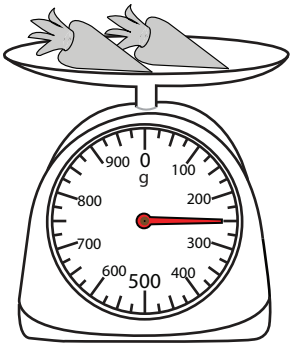

_____ g

6)

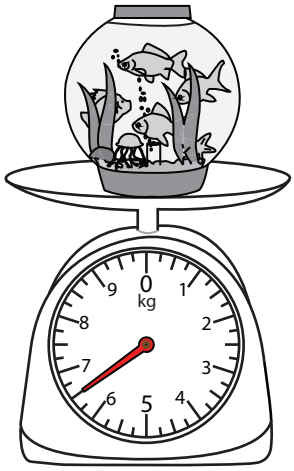

_____ kg

7)

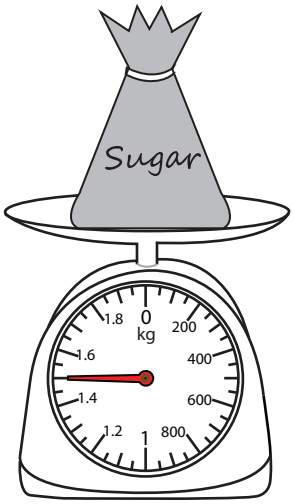

_____ kg

8)

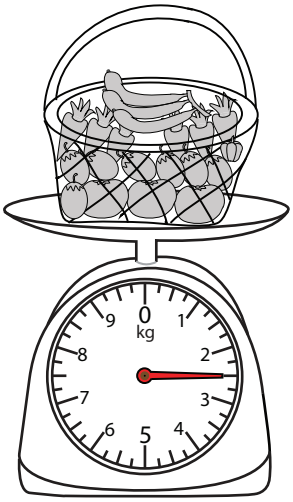

_____ kg

9)

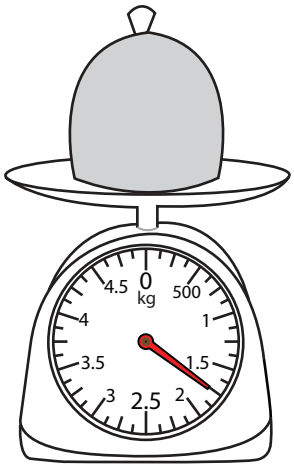

_____ kg

Name : _____ Score : _____

Answer Key

Measure the weight of each object.

1)

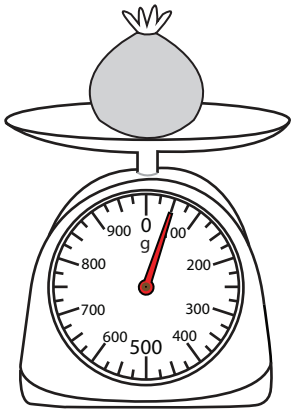

50 g

2)

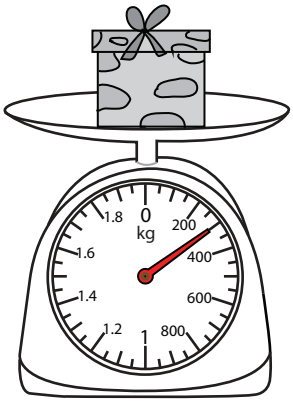

300 g

3)

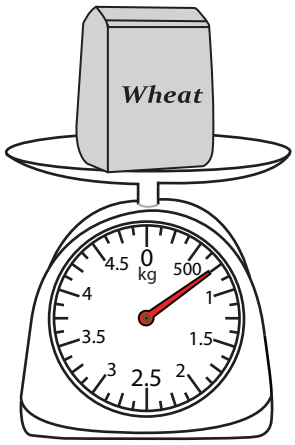

750 g

4)

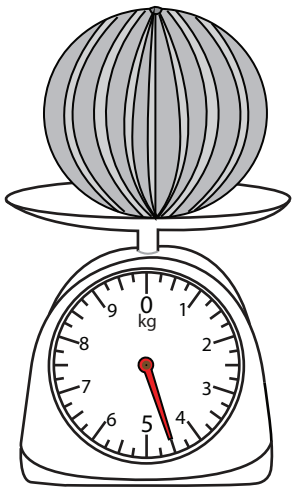

4.5 kg

5)

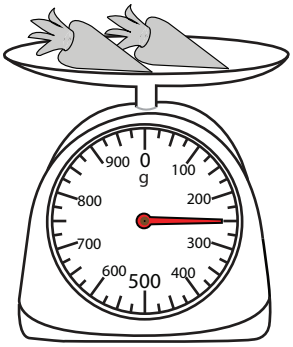

250 g

6)

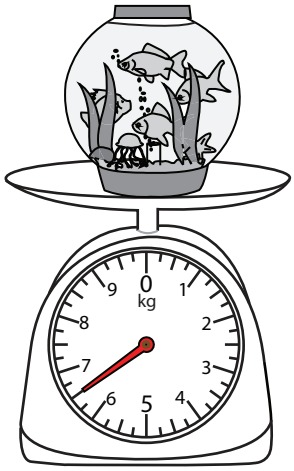

6.5 kg

7)

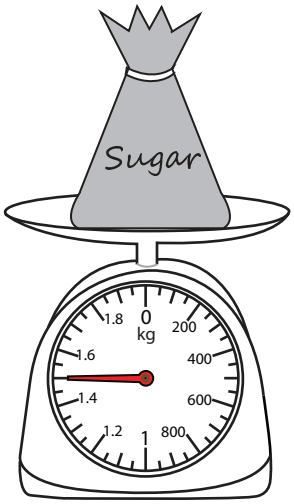

1.5 kg

8)

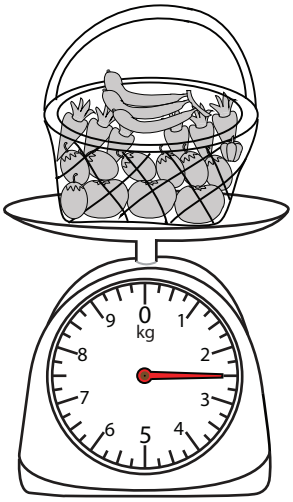

2.5 kg

9)

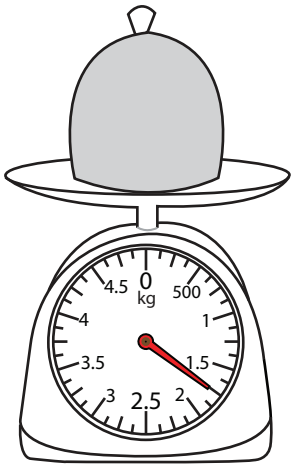

1.75 kg